Student Honor Pledge:
All work submitted is completed by me directly without the use of any unauthorized resources or assistance
Initials: _____

Midterm Exam

(October 19th @ 5:30 pm)

Presentation and clarity are very important! Show your procedure!

PROBLEM 1 (24 PTS)

a) Complete the following table. The decimal numbers are unsigned: (5 pts.)

Decimal	BCD	Binary	Reflective Gray Code
27			
			100101
	000100110011		

b) Complete the following table. The decimal numbers are signed. Use the fewest number of bits in each case: (15 pts.)

REPRESENTATION			
Decimal	**Sign-and-magnitude**	**1's complement**	**2's complement**
			1111
	1111		
		01011	
-27			
		1111	
			1000000

c) Convert the following decimal numbers to their 2's complement representations. (4 pts)

✓ -27.25 ✓ 26.5

PROBLEM 2

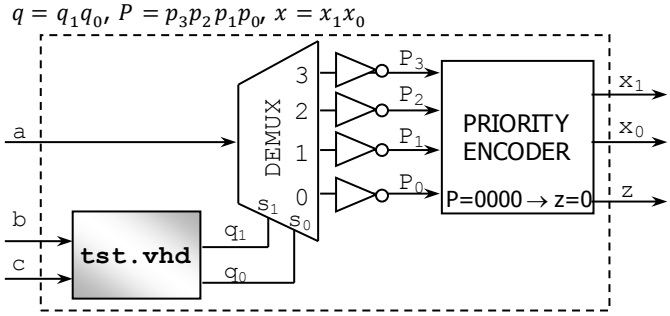

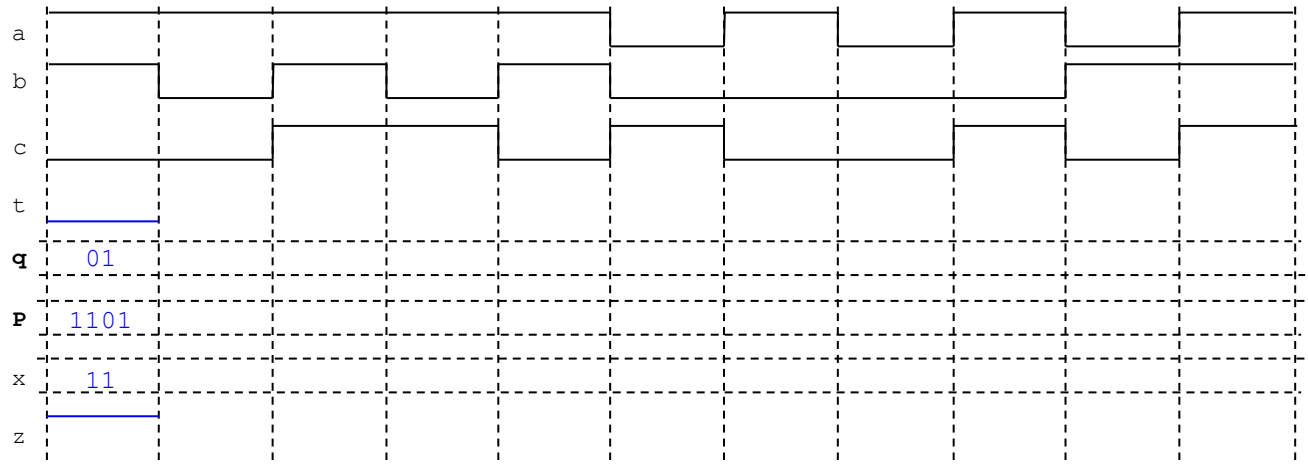

(17 PTS)

- Complete the timing diagram of the following circuit. The VHDL code (`tst.vhd`) corresponds to the shaded circuit.

$q = q_1q_0$, $P = p_3p_2p_1p_0$, $x = x_1x_0$

```
library ieee;
use ieee.std_logic_1164.all;

entity tst is
  port (b, c : in std_logic;
        q: out std_logic_vector(1 downto 0));
end tst;
```

```
architecture bhv of tst is

   signal t: std_logic;

begin

  t <= b xnor c;
  process (b,c,t)
  begin
     q <= b & c;
     if t = '0' then
        q <= c & b;
     end if;
  end process;

end bhv;
```

PROBLEM 3

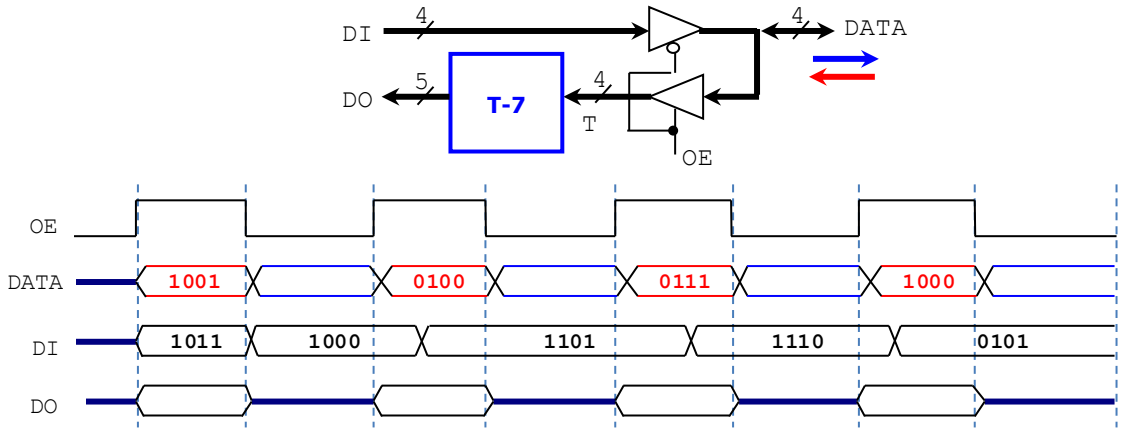

(12 PTS)

- Complete the timing diagram (signals DO and $DATA$) of the following circuit. The circuit in the blue box computes the signed operation T-7, with the result having 5 bits. T is a 4-bit signed (2C) number.

PROBLEM 4

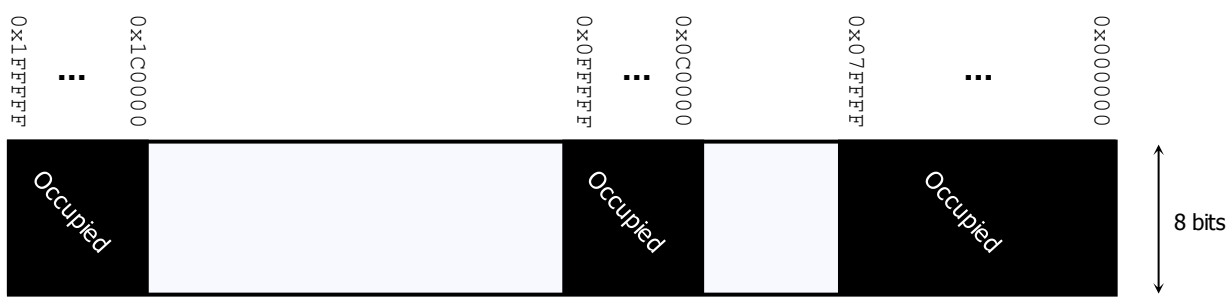

(12 PTS)

- The figure below depicts the entire memory space of a microprocessor. Each memory address occupies one byte. 1KB = 2^{10} bytes, 1MB = 2^{20} bytes, 1GB = 2^{30} bytes
  - ✓ What is the size (in bytes, KB, or MB) of the memory space? What is the address bus size of the microprocessor? (3 pts.)
  - ✓ If we have a memory chip of 256 KB, how many bits do we require to address those 256 KB of memory? (1 pt.)
  - ✓ We want to connect the 256 KB memory chip to the microprocessor. For optimal implementation, we must place those 256 KB in an address range where every address shares some MSBs. Provide a list of all the possible address ranges that the 256 KB memory chip can occupy. You can only use the non-occupied portions of the memory space as shown below.

PROBLEM 5 (18 PTS)

a) Perform the binary unsigned subtraction of these unsigned integers. Use the fewest number of bits n to represent both operators. Indicate every borrow from b_0 to b_n. Determine whether we need to keep borrowing from a higher byte. (6 pts)
   - ✓ `30 - 47`

b) Perform the binary operation of these numbers, where numbers are represented in 2's complement. Indicate every carry from c_0 to c_n. Use the fewest number of bits to represent the summands and the result so that overflow is avoided. (8 pts)
   - ✓ `30 - 47`

c) Perform binary multiplication of the following numbers that are represented in 2's complement arithmetic. (4 pts)
   - ✓ `-9 x 12`

PROBLEM 6 (17 PTS)

- Given the following Boolean function: $f(x,y,z) = \prod M(3,4)$
  a) Provide the simplified expression for f and sketch this circuit using logic gates. (4 pts)
  b) Implement the previous circuit using <u>ONLY</u> 2-to-1 MUXs (AND, OR, NOT, XOR gates are not allowed). (13 pts)